Compare Numbers

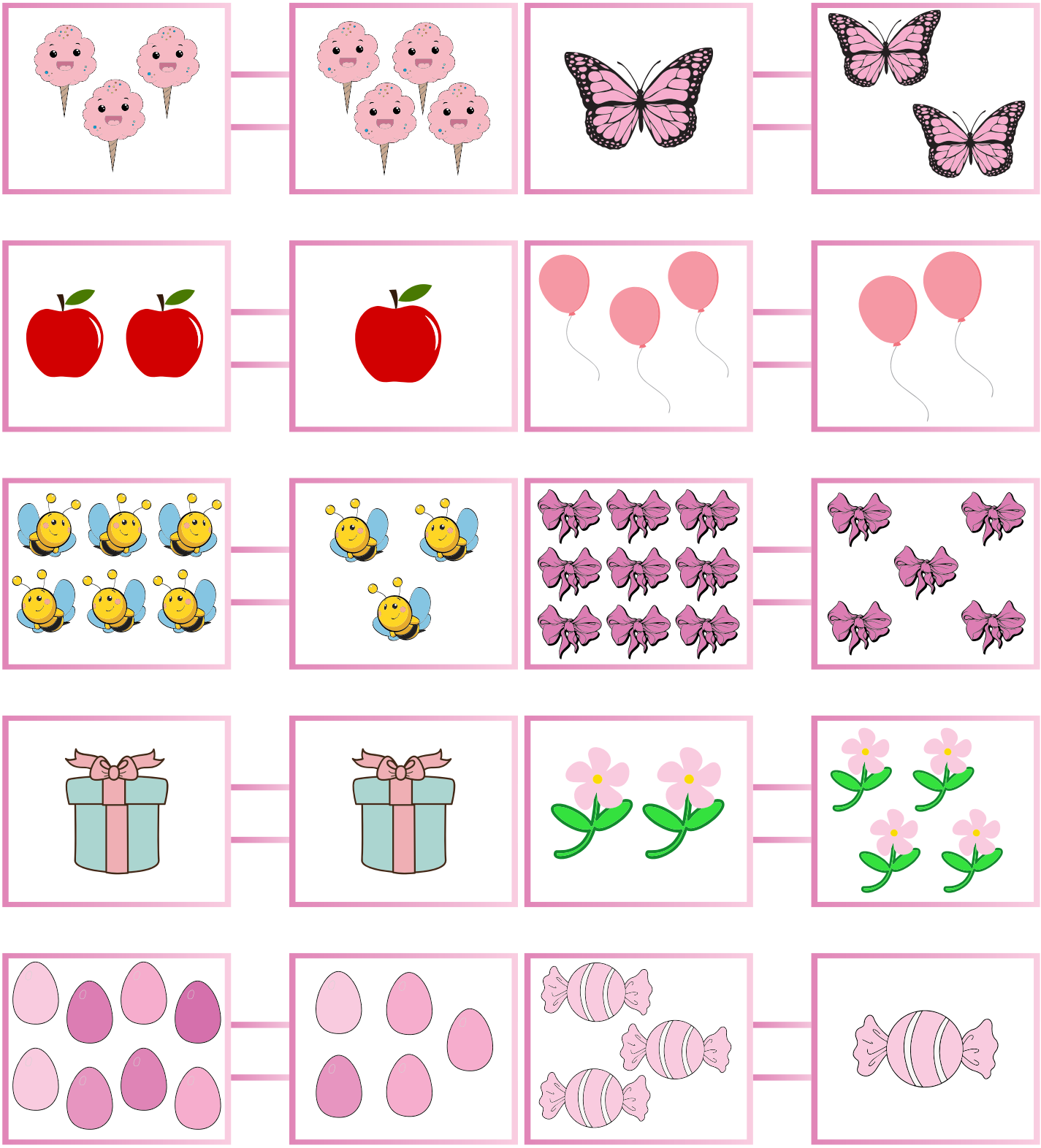

Write the correct symbol (<,>,=) for each pair.

Answer key

Compare Numbers

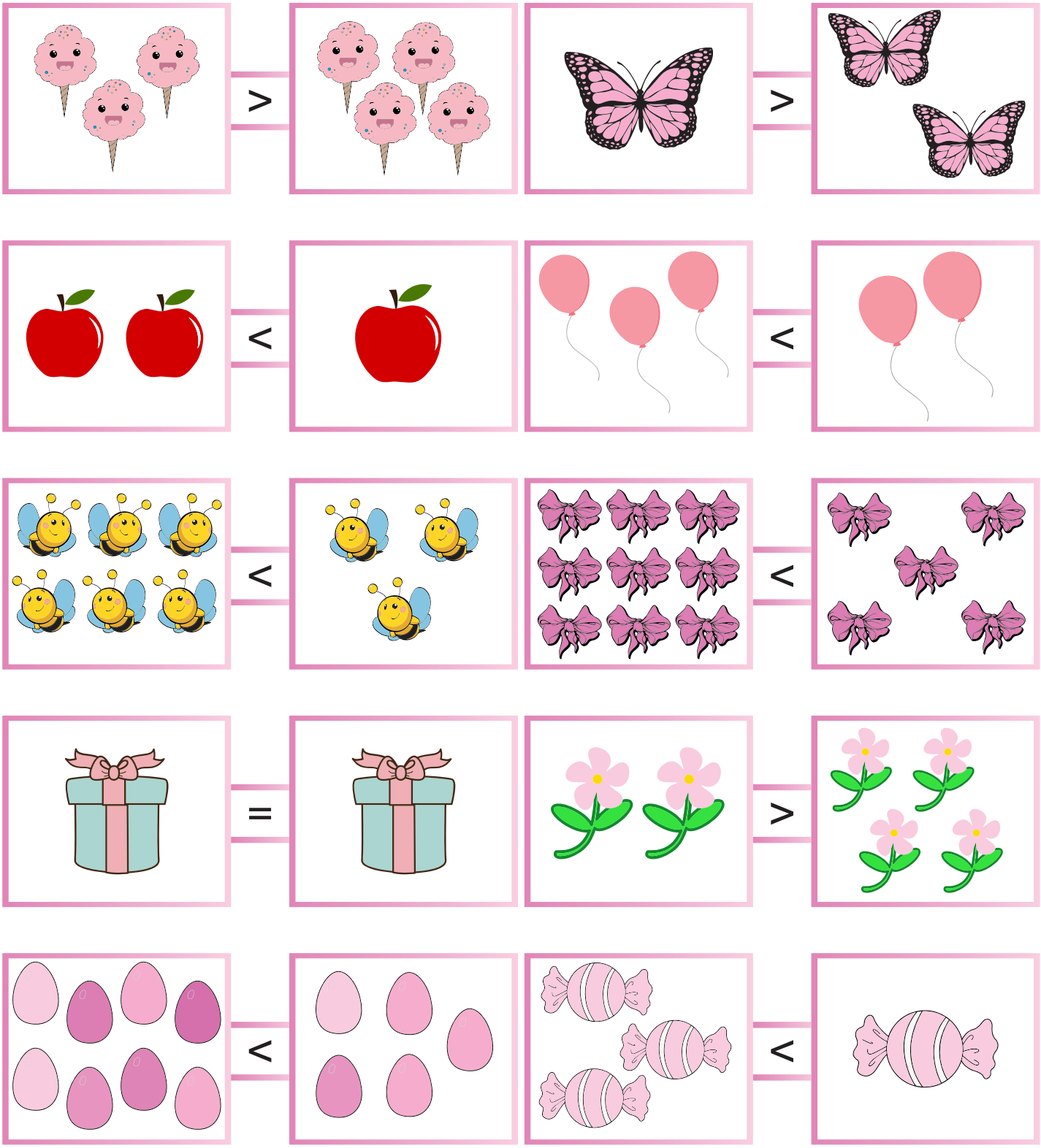

Write the correct symbol (<,>,=) for each pair.